Name: _____ **Year:** _____ **Date:**_____

Task 1: Work out the sums in the diagrams.

Diagrams	Sums	Answer
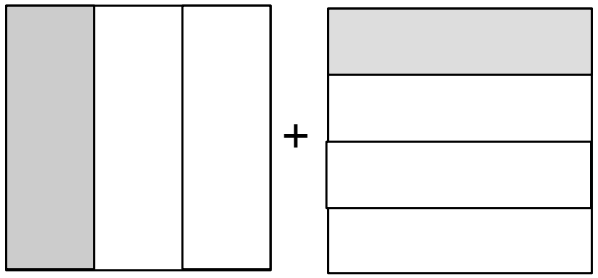	$\frac{1}{3} + \frac{1}{4} = \frac{\quad}{\quad} + \frac{\quad}{\quad}$	
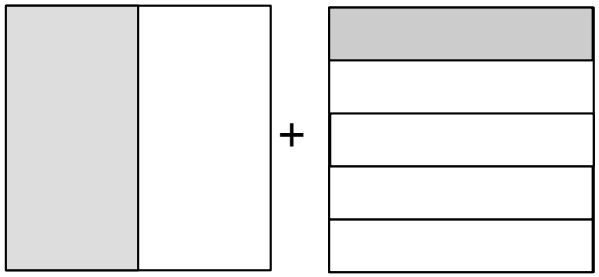		
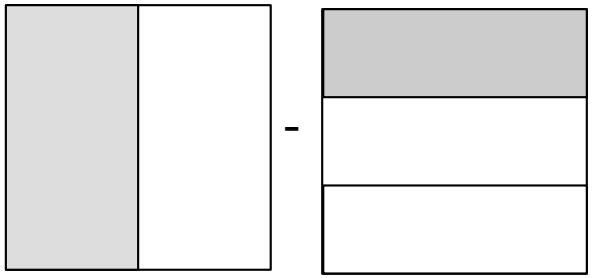		

Diagrams	Sums	Answer
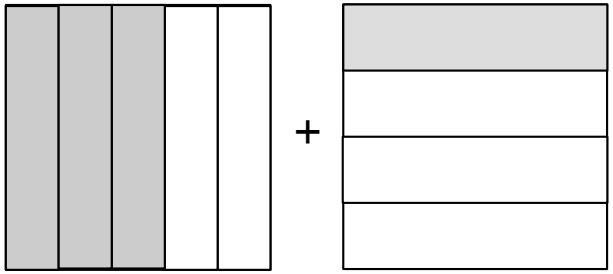		
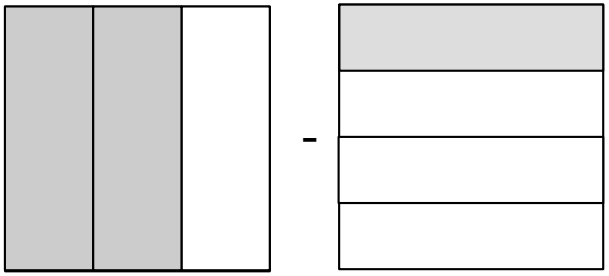		
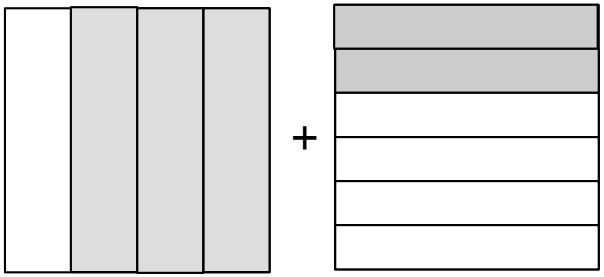		